Maths

Level One

Task Eight

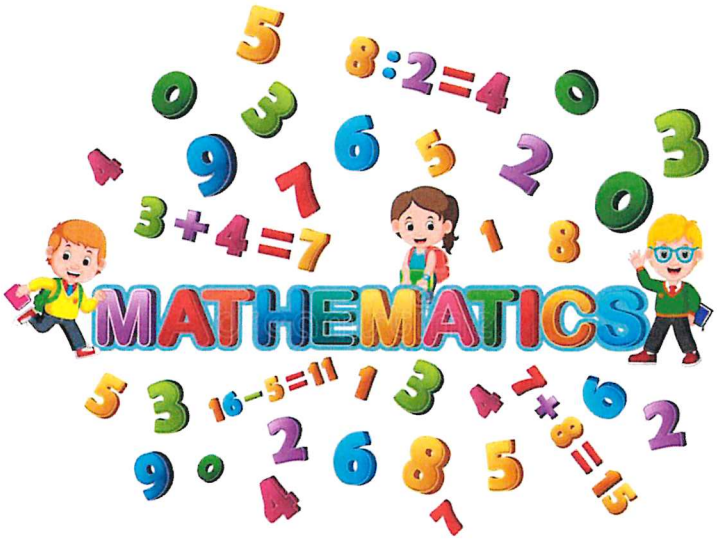

Can you remember the name of each shape

2D and 3D Shapes

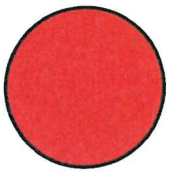
circle

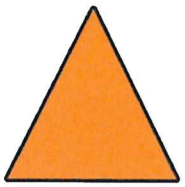
triangle

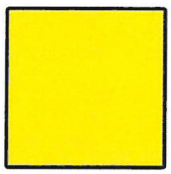
square

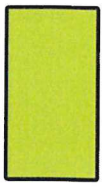
rectangle

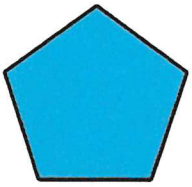
pentagon

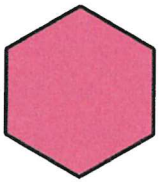
hexagon

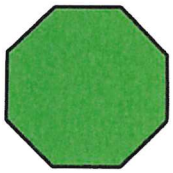
octagon

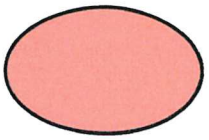
oval

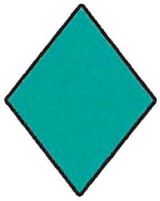
rhombus

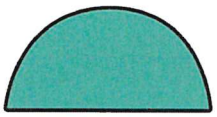
semicircle

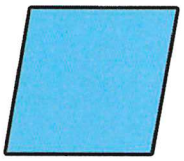
parallelogram

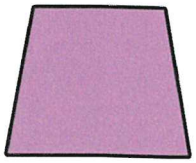
trapezium

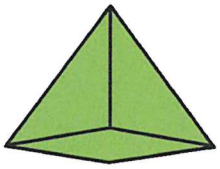
square-based pyramid

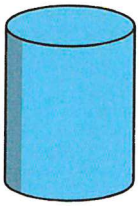
cylinder

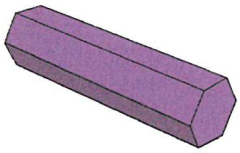
hexagonal prism

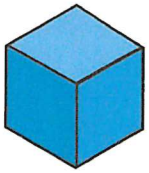
cube

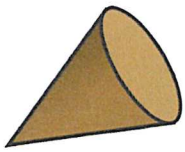
cone

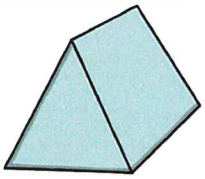
triangular prism

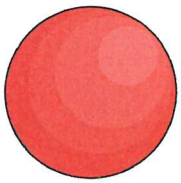
sphere

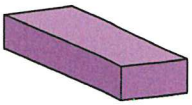
cuboid

twinkl www.twinkl.co.uk

2D Shape Colouring

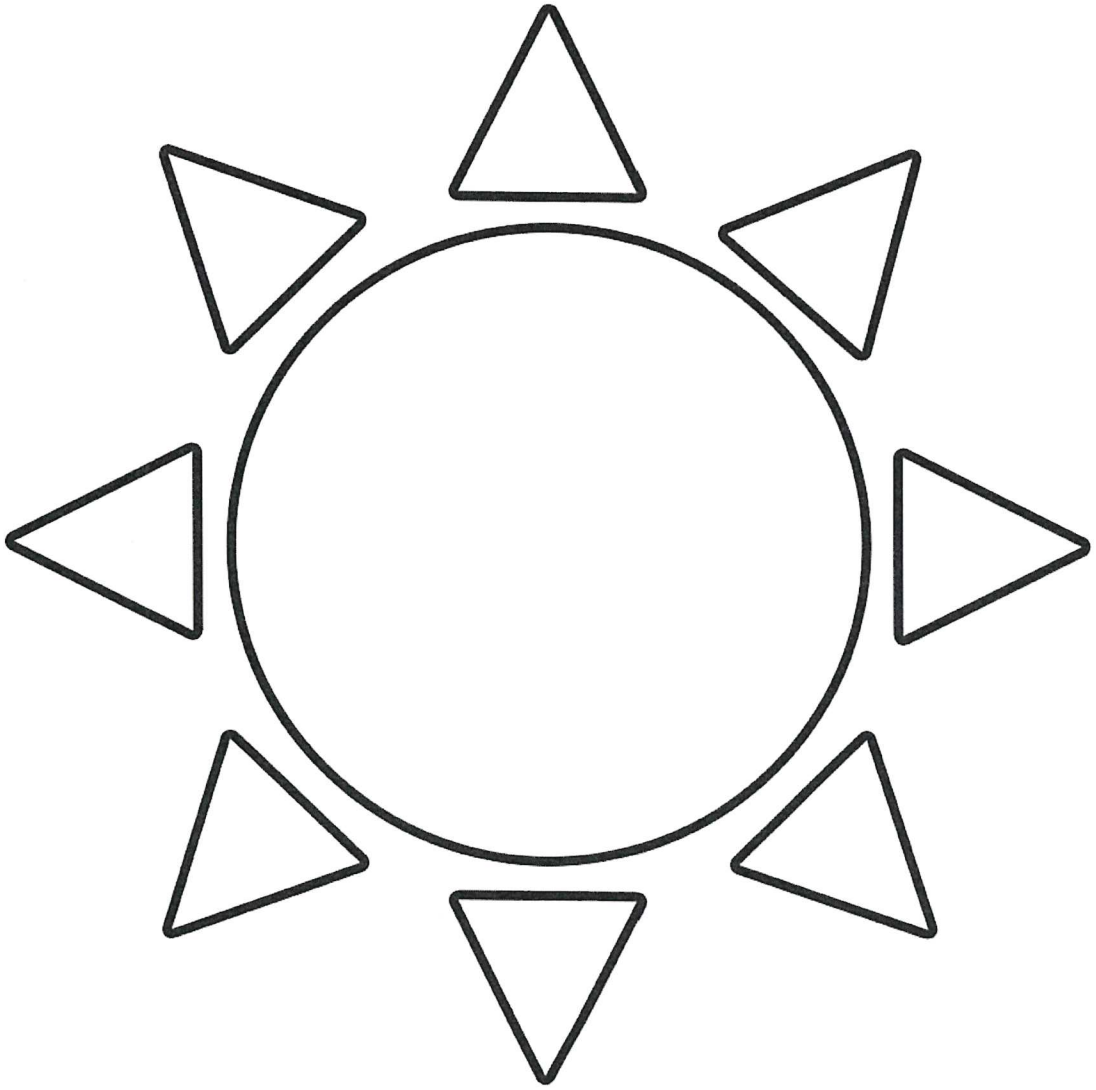

Can you colour the shapes to complete the picture?

Key:

= yellow

= orange

2D Shape Colouring

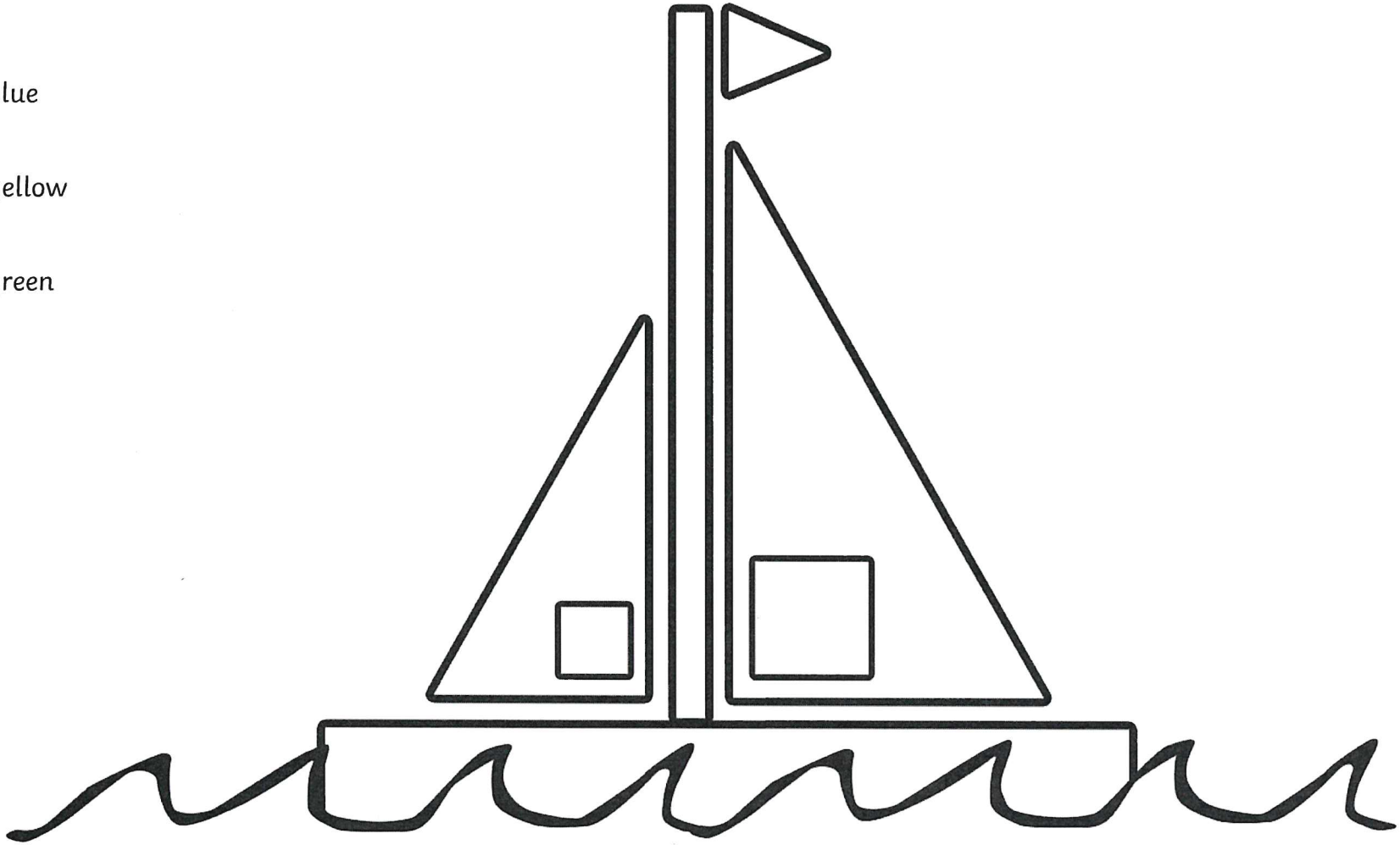

Can you colour the shapes to complete the picture?

Key:

= blue

= yellow

= green

English

Level One

Task Eight

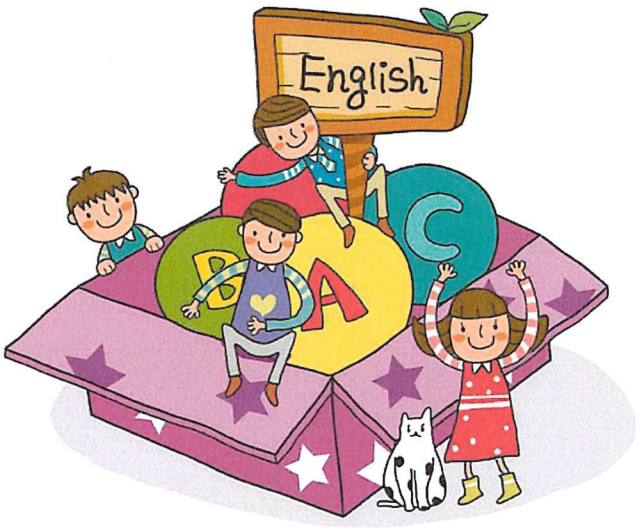

UNIT 4

Time for a Drink

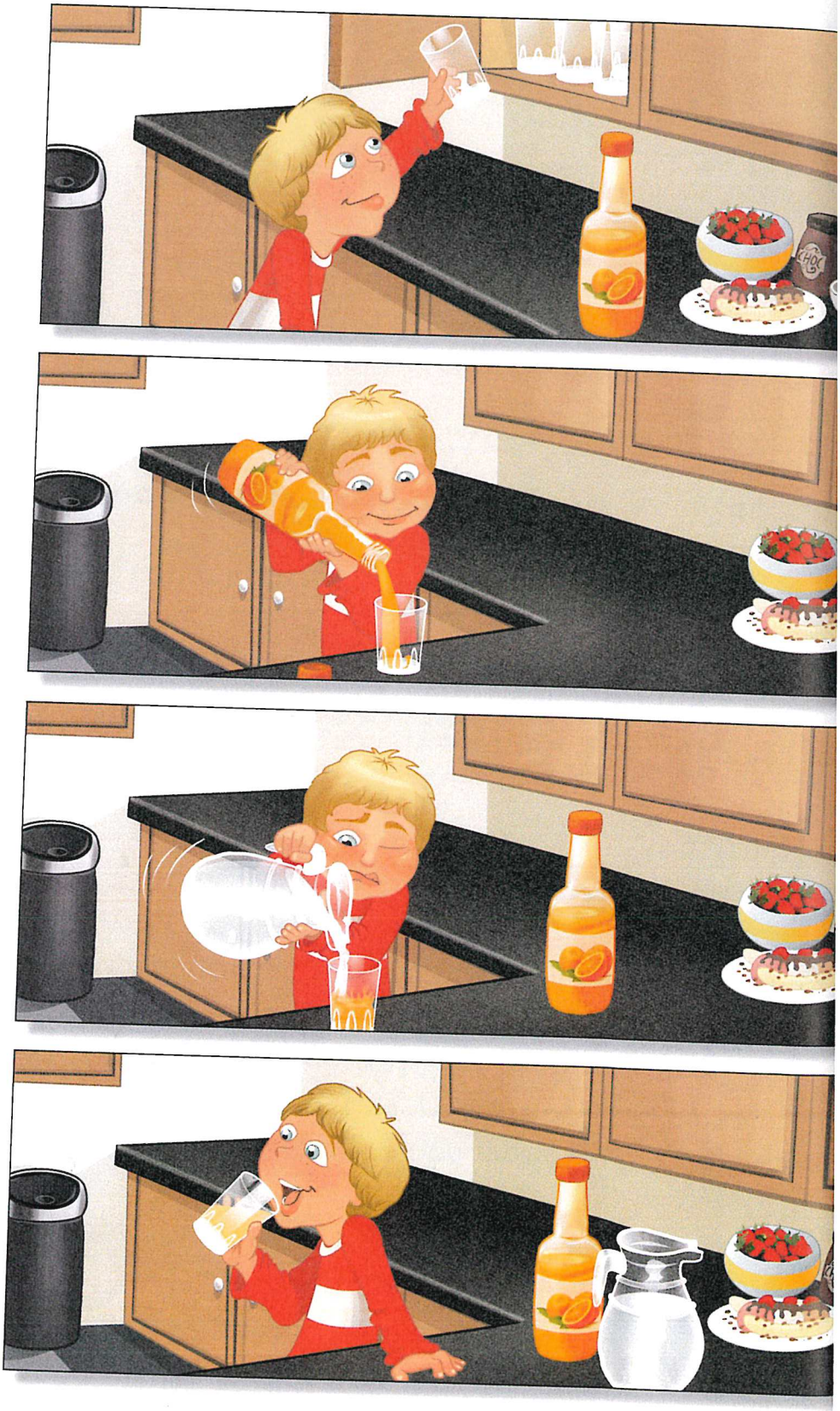

Write

Copy and complete the sentences.

1 The boy is making a _____.

drink banana split

2 He pours juice into a _____.

mug glass

3 The boy adds water from the _____.

tap jug

4 He _____ the glass of squash.

drinks gives away

5 Write a list of what is needed to make a glass of squash.

6 Look at the pictures again. How do we know the boy is making the drink carefully?

7 Write instructions for each picture.
Here are some words to help.

squash	glass	water	pour
jug	drink	first	then